Animal or Plant Cell?

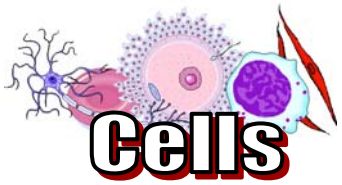

Suggest whether each of the cells shown is from an animal or plant. Give reasons for your decision and label any parts that you recognise.

Pictures (label any parts you recognise)	Animal or Plant	Reasons for decision
1 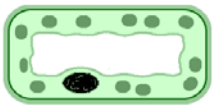		
2 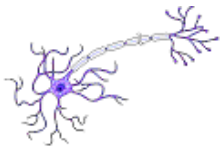		
3 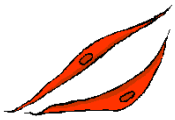		
4 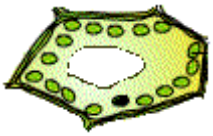		
5 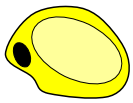		
6 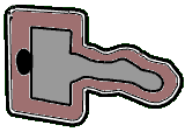		
7 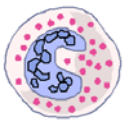		

© ORB Education. Visit http://www.orbeducation.com for a range of quality teaching materials.